MATEMATİK

1. SINIF

Adı Soyadı : .....

Numarası : .....

Konu: Azlık - Çokluk Etkinliği 1

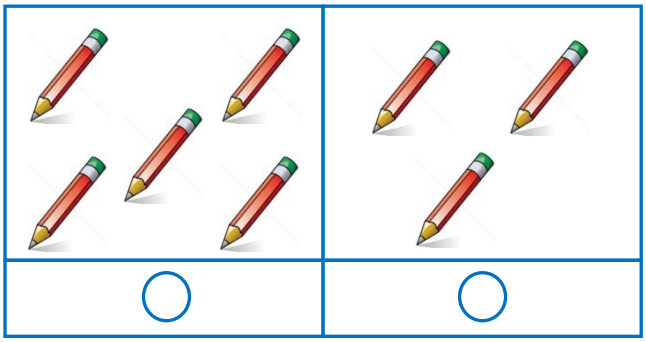

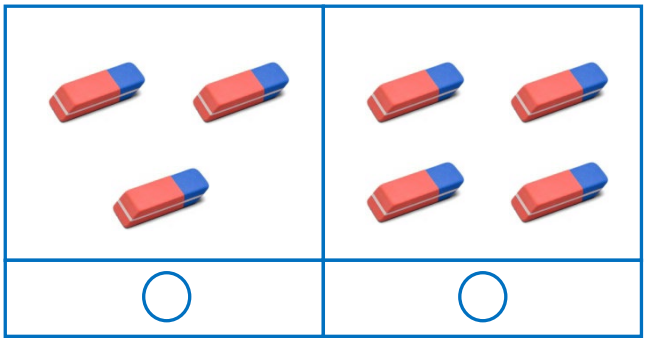

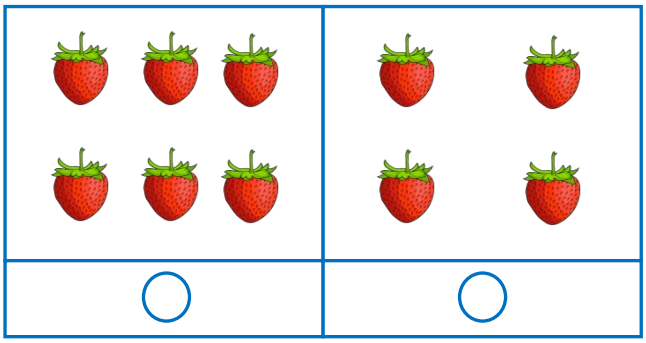

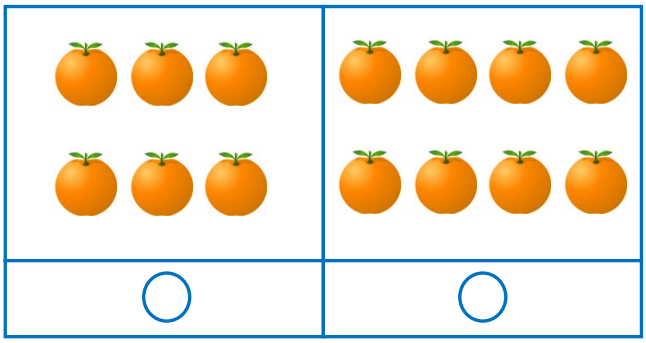

Aşağıdaki varlıkları sayınız. Daha az varlığın bulunduğu grubun altındaki kutucuğu "X" ile işaretleyiniz.

Aşağıdaki varlıkları sayınız. Daha çok varlığın bulunduğu grubun altındaki kutucuğu "X" ile işaretleyiniz.

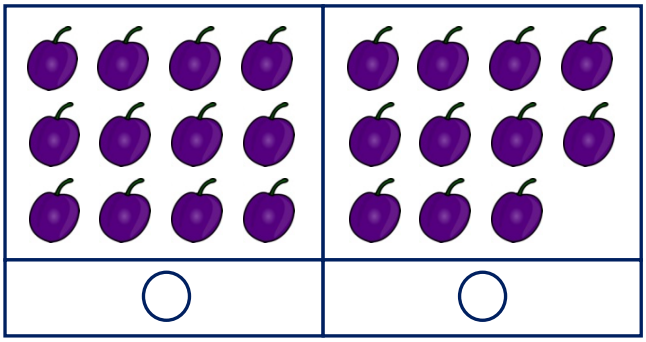

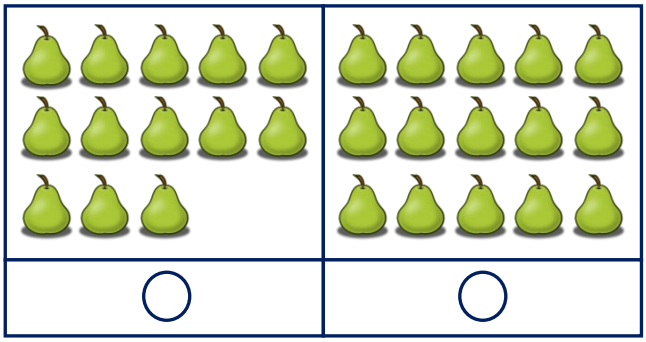

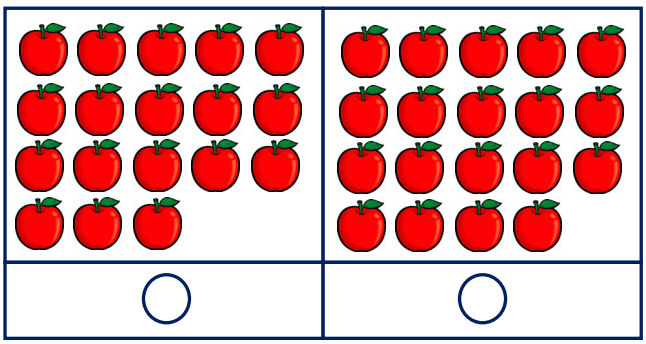

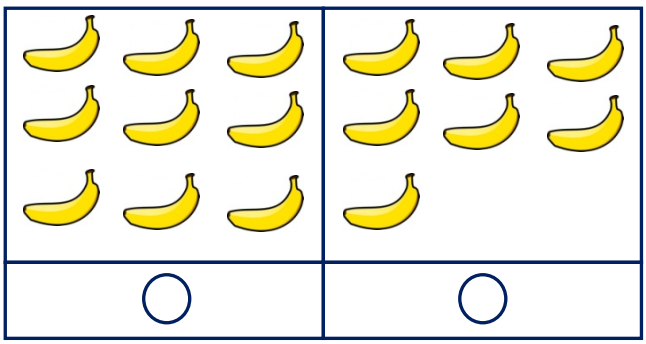

Gruplardan varlık sayısı en az olanı "X" ile işaretleyiniz.

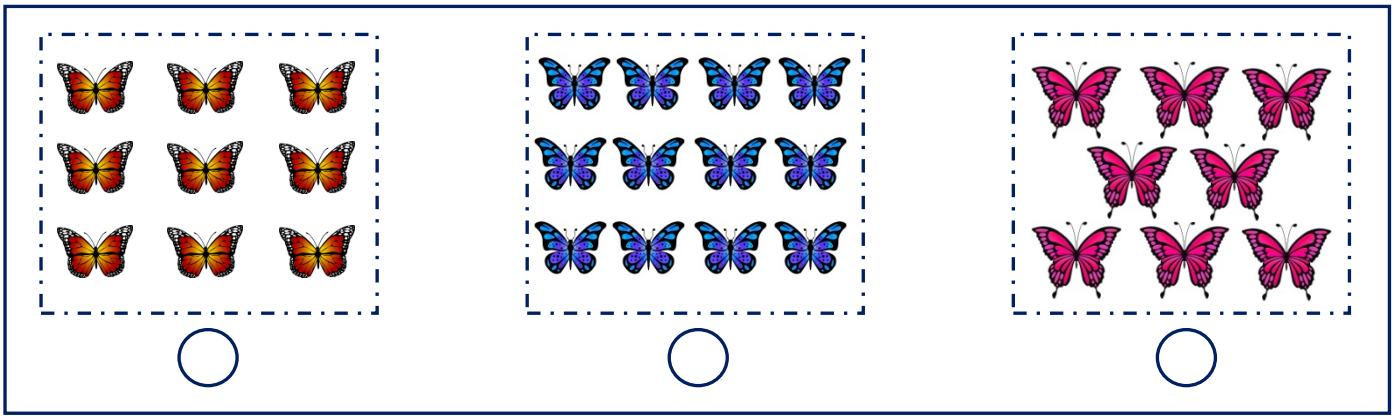

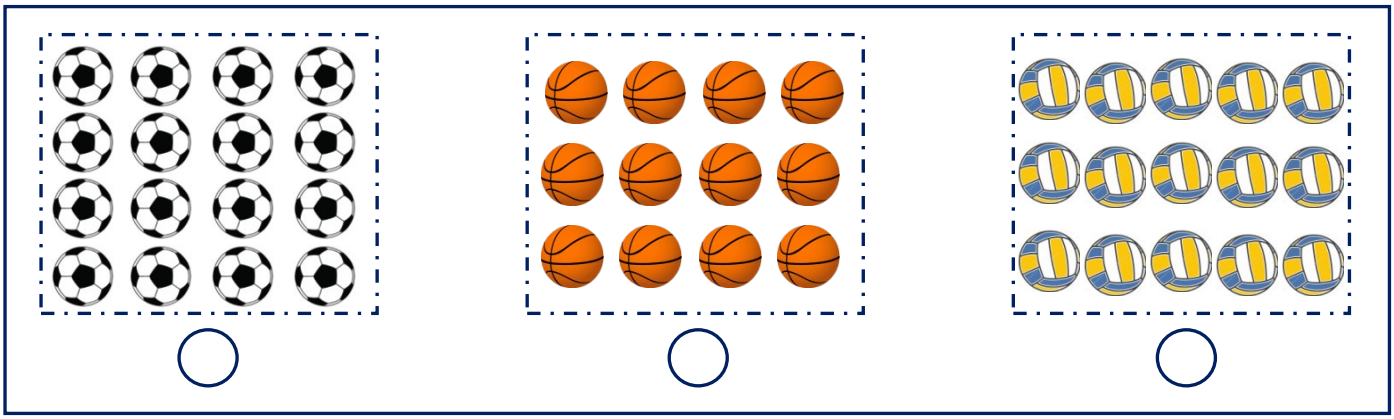

Gruplardan varlık sayısı en çok olanı "X" ile işaretleyiniz.

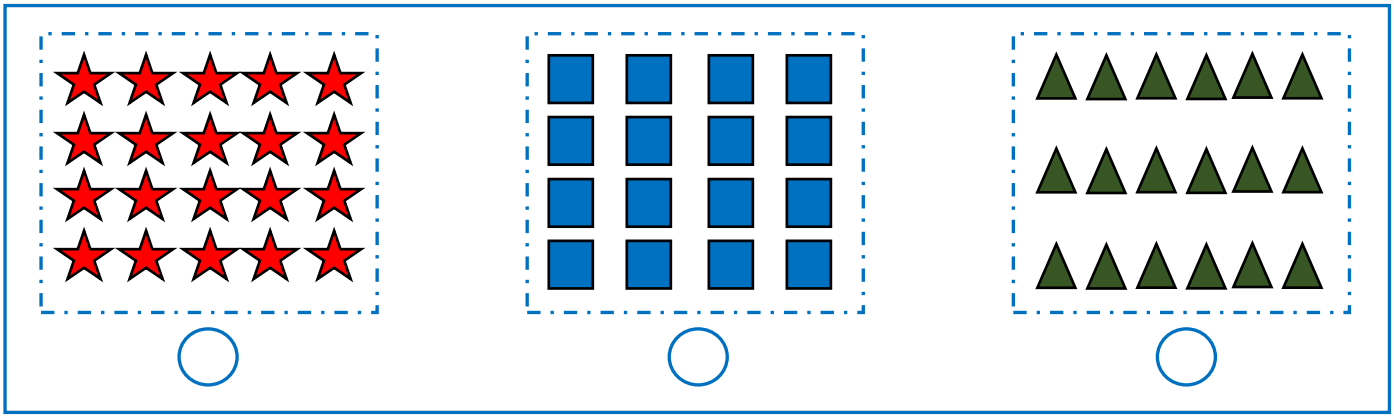

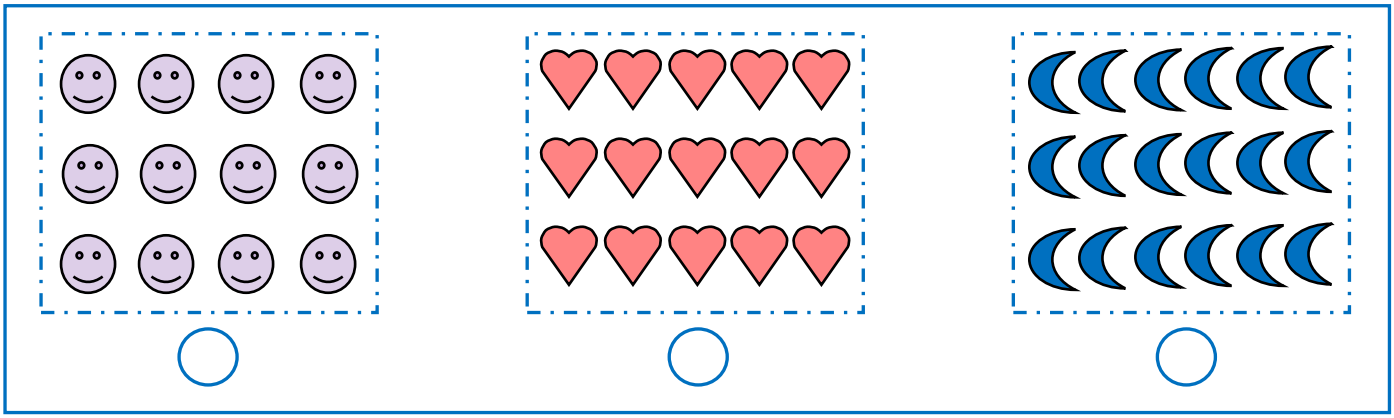